ARCH 331. Assignment #2

Date: 6/4/13, *due 6/6/13* *Pass-fail work*

Problems: supplemental problems (2A, etc.) **and** from Onouye, Chapters 2, 3 & 4.
*Notes: Problems marked with a * have been altered with respect to the problem stated in the text.*
The "Find, Given, Solution" format ***is required*** *unless noted.*
Selected problems not required to be worked will be announced in class.

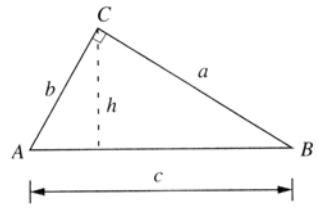

(5%) 2A) In the right triangle *ABC* shown, $c = 25$ ft and angle $A = 48°$.
Determine a) side *a*, b) side *b*, and c) height *h*. *(math)*

Partial answer to check with: h = 12.43 ft

Problem 2A)

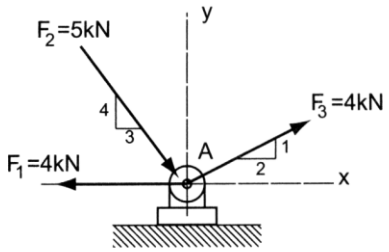

(12%) *2.3.5 Determine the resultant using the sequence F_1 to F_2 to F_3. ~~Scale: 10 mm = 1 kN~~ *(force component method)*

Partial answers to check with: R = 3.4 kN,
θ = -40.6° (below +x)

Problem 2.3.5

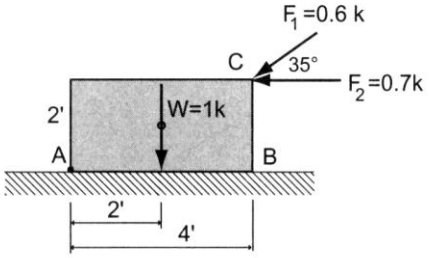

(13%) **2.4.2** A 1000-lb. crate is subjected to two applied forces at ***C***. Determine the moment about points ***A*** and ***B*** due to forces F_1, F_2, and the weight ***W***. (*moment of a force and of force components)*

Partial answers to check with: $M_A = -1.0^{k\text{-}ft}$
$M_B = +4.4^{k\text{-}ft}$.

Problem 2.4.2

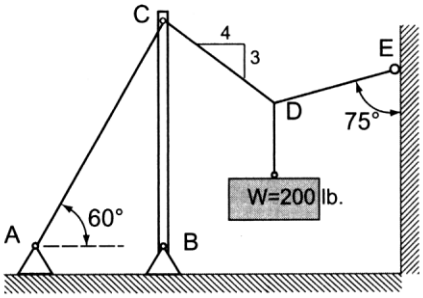

(26%) **3.1.8** A 200-lb. weight is supported by cables *DC, AC,* and *DE* and by the vertical pole *BC*. Determine all cable forces and the force in the pole *BC*. (*equilibrium of a particle)*

Partial answers to check with: DE = 203 lb,
DC = 246 lb, AC = 393 lb, BC = 488 lb (C)

Problem 3.1.8

MORE NEXT PAGE

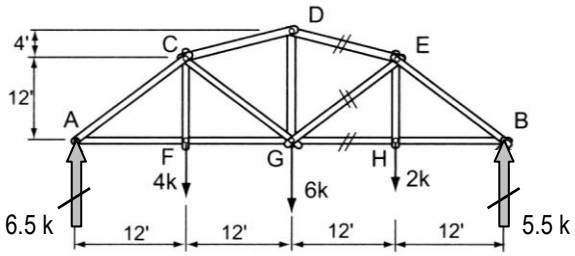

(35%) ***4.1.15** A bowstring or crescent truss is loaded as shown. Determine all member forces ~~in DE, EG, and GH.~~ using the method of joints, and knowing there is a vertical support force of 6.5 k up at A, and 5.5 k up at B.

(method of joints)

Partial answers to check with: AC = -9.2 k, CF = 4 k, CG = 0.4 k, HG = 5.5 k, ED = -7.12 k, EG = 1.77 k, EB = -7.78 k.

Problem 4.1.15

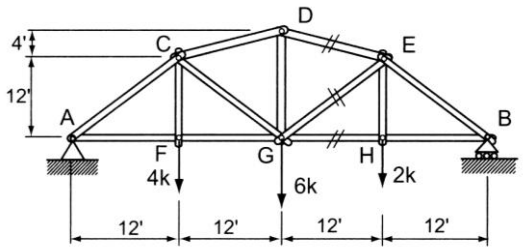

(9%) 2B) For the truss of problem *4.1.15, use Multiframe software to find all member forces to verify your work from method of joints. <u>You will be assigned a standard wide-flange (W) steel section to use posted in My Grades on eCampus</u>. Model the force at A using a pin support (triangle) and the force at B using a roller support (triangle with wheels) as shown in the figure. Submit the data file (.mfd) on eCampus (under Assignments: Assignment 2) and provide a print of the axial forces diagram (P).

Note: The "Find, Given, Solution" format is not required.